Name: Date:

Identifying Polygons

Identify the polygons.

1.

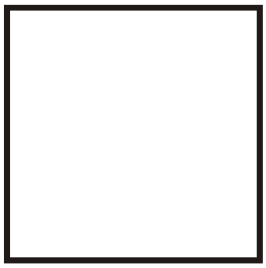

2.

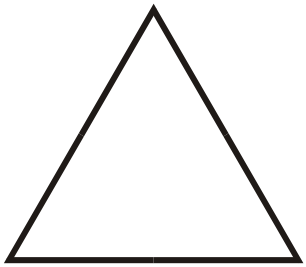

3.

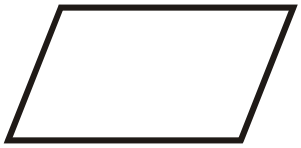

4.

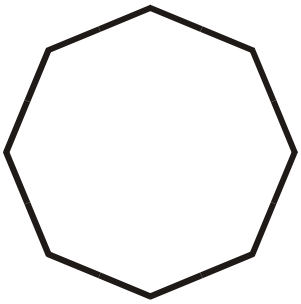

5.

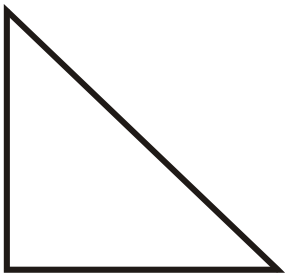

6.

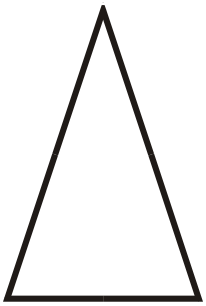

7.

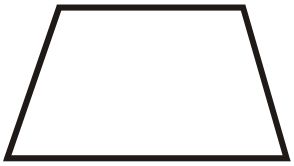

8.

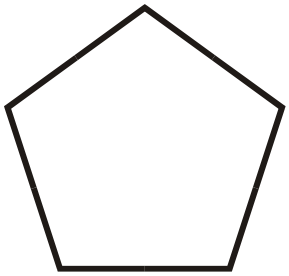

9.

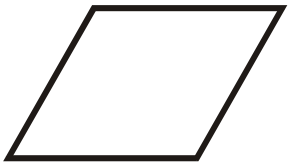

10.

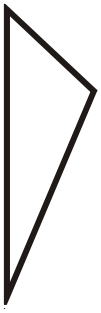

11.

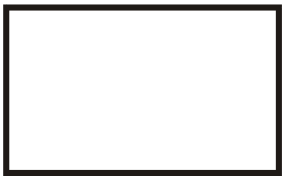

12.

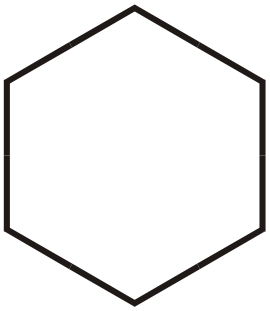

Name: Date:

ANSWER KEY

Identifying Polygons

Identify the polygons.

1. 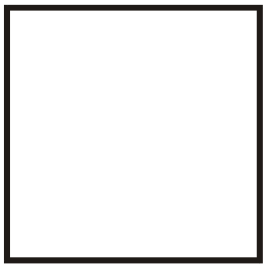

Square

2. 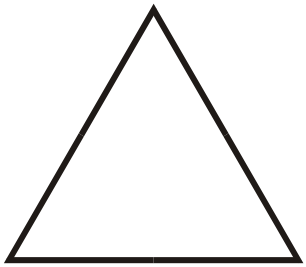

Equilateral Triangle

3. 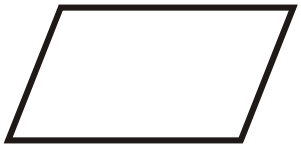

Parallelogram

4. 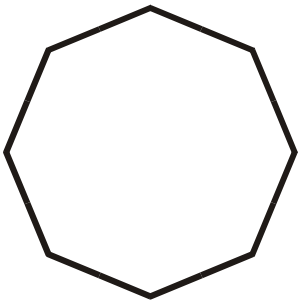

Regular Octagon

5. 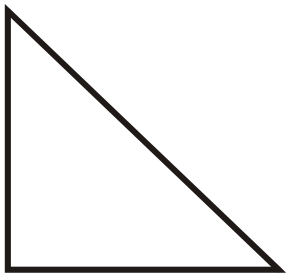

Right Triangle

6. 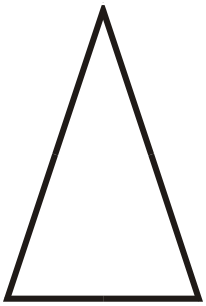

Isosceles Triangle

7. 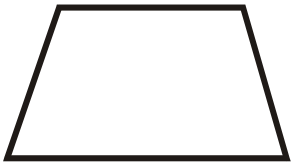

Trapezoid

8. 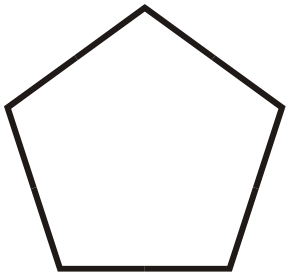

Regular Pentagon

9. 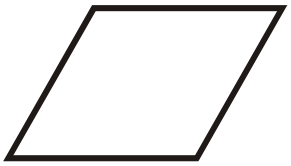

Rhombus

10. 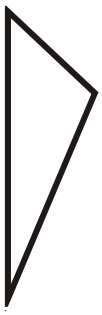

Scalene Triangle

11. 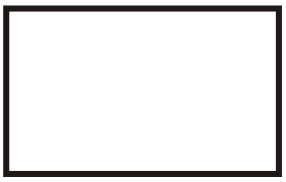

Rectangle

12. 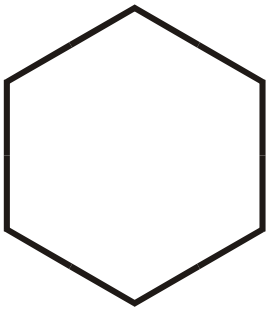

Regular Hexagon